INDIAN SCHOOL AL WADI AL KABIR

DEPARTMENT OF MATHEMATICS (2022 – 2023)

TOPIC: NUMBER CONCEPTS (101-200) **WORKSHEET 1**

RESOURCE PERSON: Mrs. Aditi Mathur

NAME: _____ CLASS: II SEC: _____ DATE: _____

Q1. Write the number names for the given numbers. Do not forget to begin the number name with a capital letter.

1. 149 - _____
2. 200 - _____
3. 113 - _____
4. 106 - _____
5. 187 - _____

Q2.

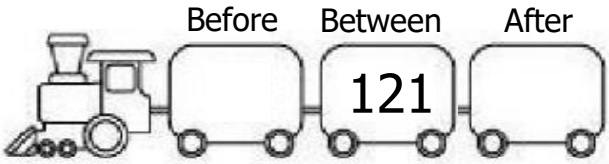

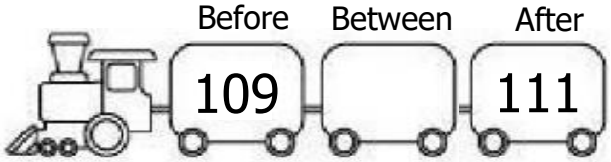

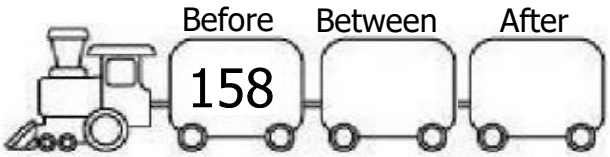

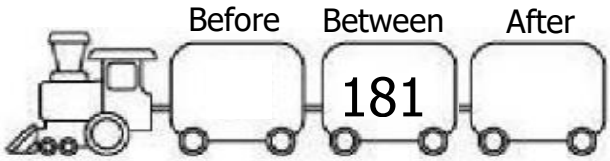

Fill the missing bogies of the train with numbers before, after or between.

Q3

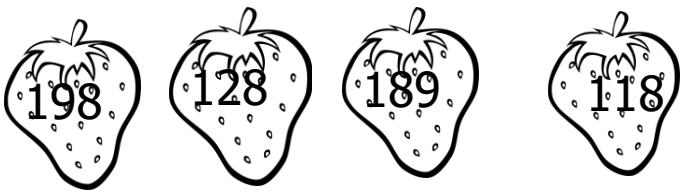

a. Colour the fruit with the largest number.

Q3

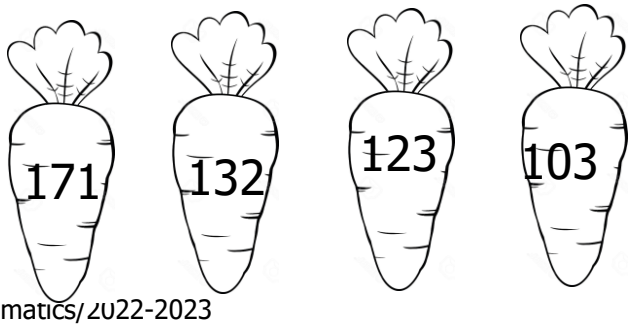

b. Colour the vegetable with the smallest number

Checked by Academic Coordinator Mrs. Sucheta Jesrani

Q4.

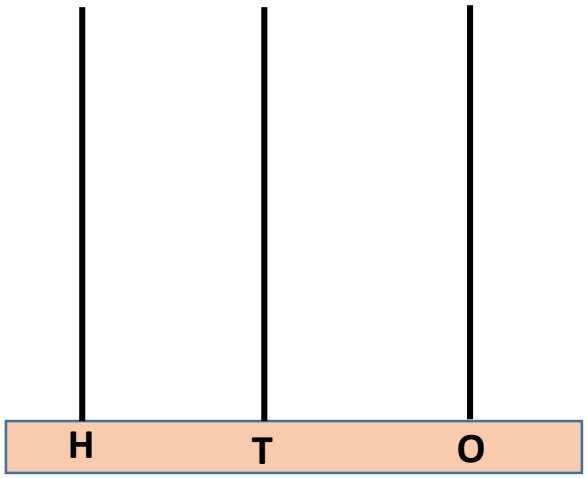

Draw the beads on the abacus for the given number and answer the questions based on it.

170

1. The number name for the given number:

   _____

2. The above given number can be expanded as:

   _____ = ____ Hundred + _____ Tens + _____ Ones

   = _____ + _____ + _____

Q5.

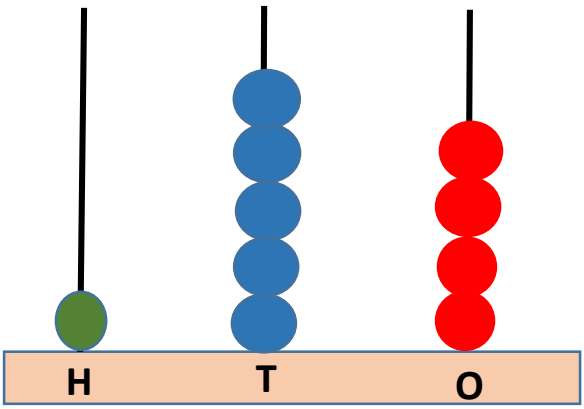

Look at the given image of the abacus and answer the questions that follow.

1. Write the number formed above _____
2. Expand the number above in two ways:

   _____ = _____+ _____+ _____

   = _____ + _____ + _____

3. The number that comes before the given number is _____